Ukulele Quiz: Chord Tones (3 minutes, v. 3)

© James Hill
www.ukuleleintheclassroom.com

1) Name the chord. 2) Write and name each note in the chord.

1.

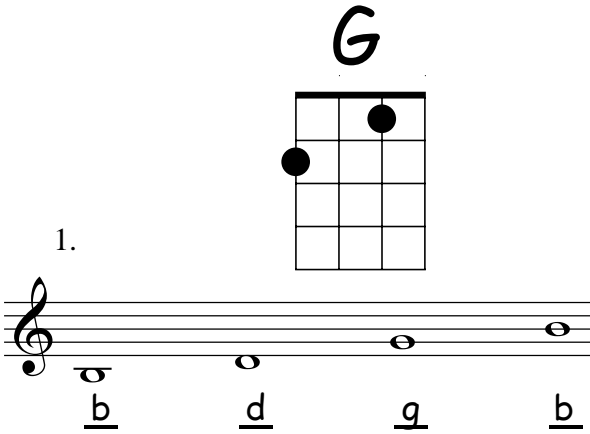

2.

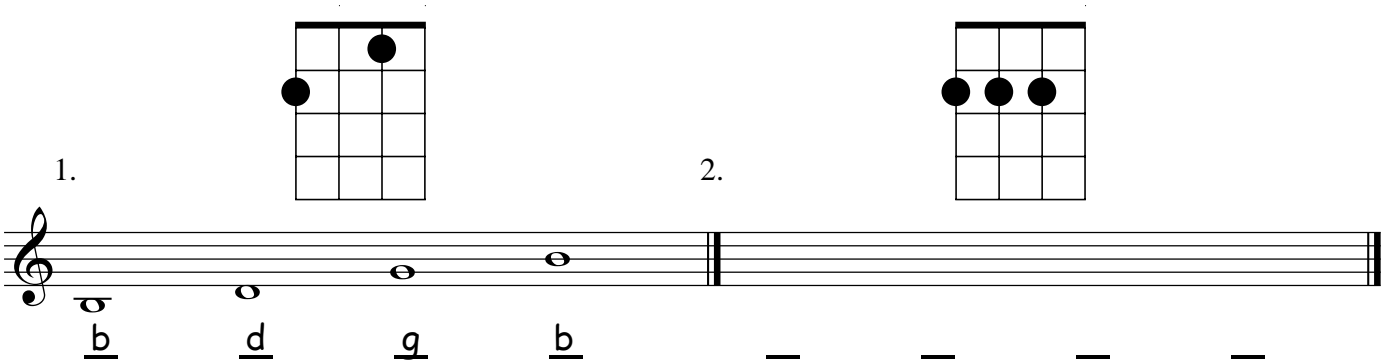

3.

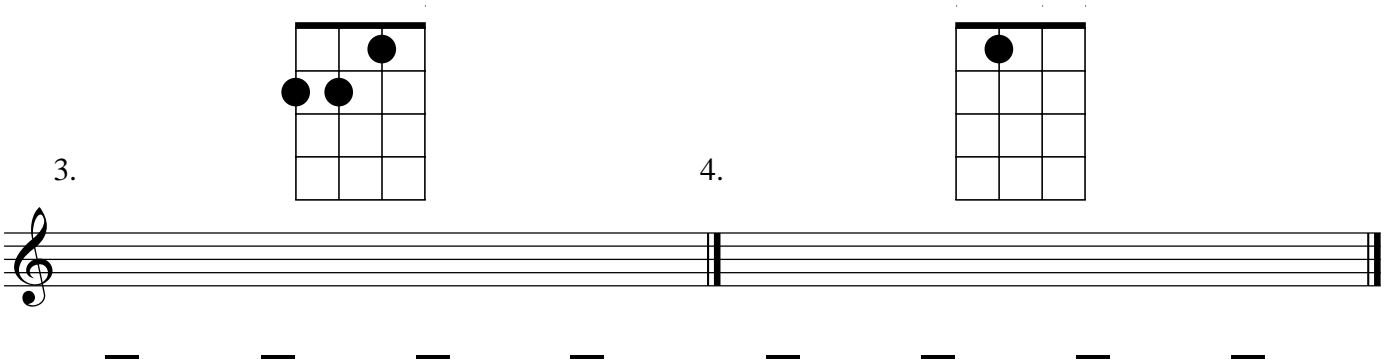

4.

5.

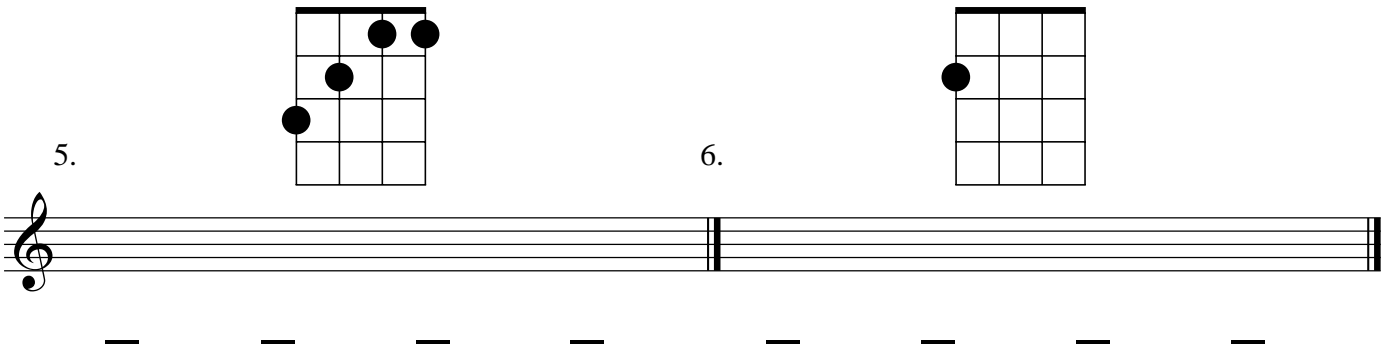

6.

7.

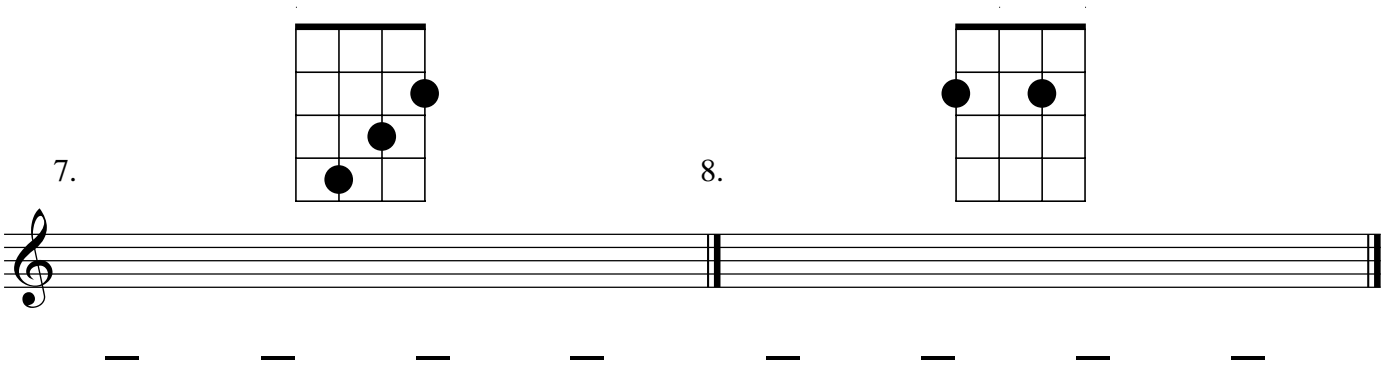

8.