# Ukulele Quiz: Chord Tones (3 minutes, v. 2)

© James Hill
www.ukuleleintheclassroom.com

1) Name the chord. 2) Write and name each note in the chord.

D

1.

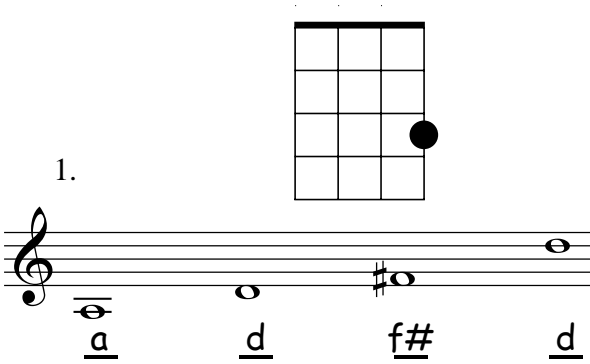


2.

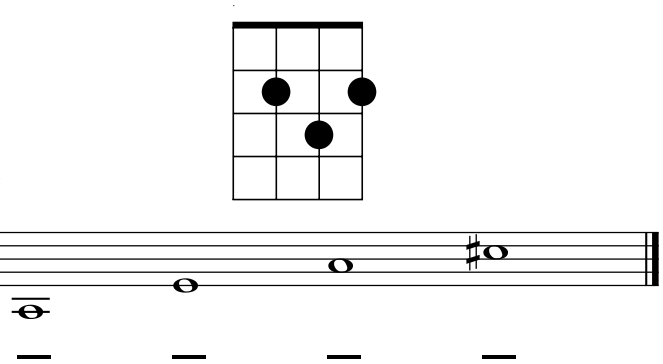

3.

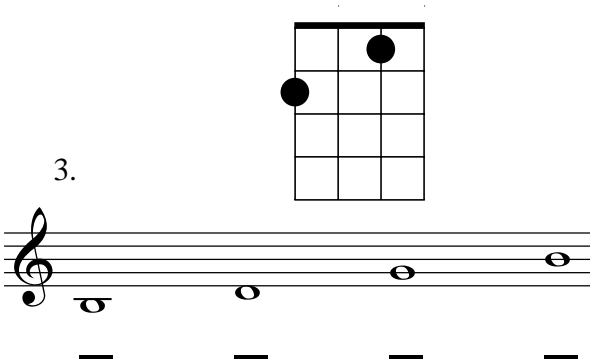

4.

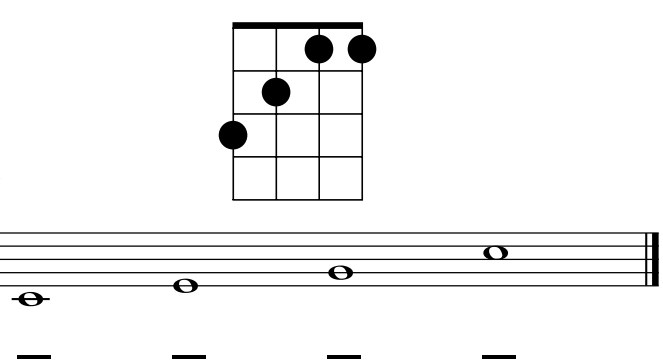

5.

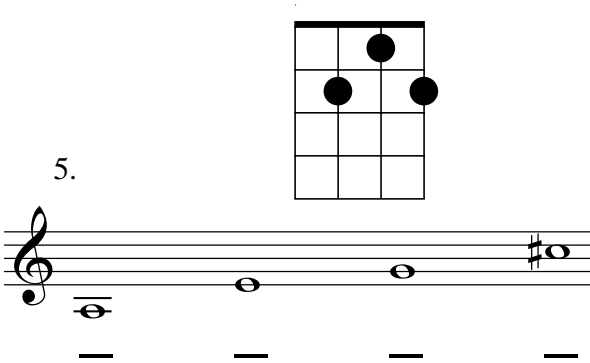

6.

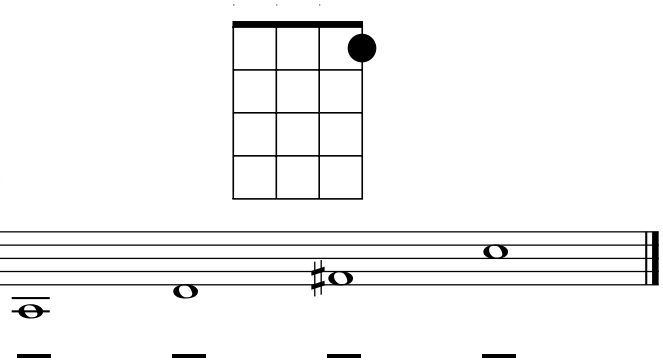

7.

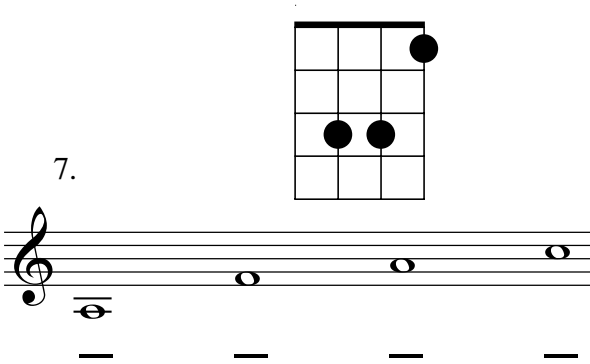

8.

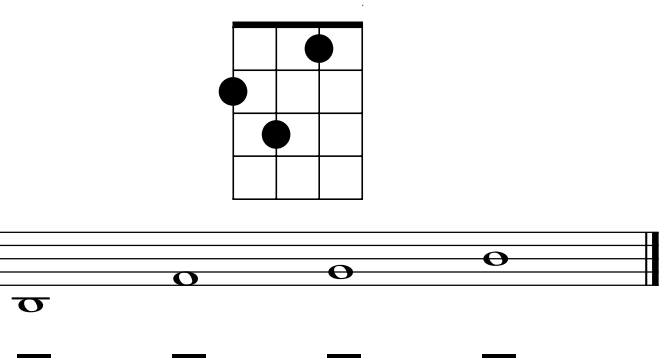